NIVEAU 2 ☆☆

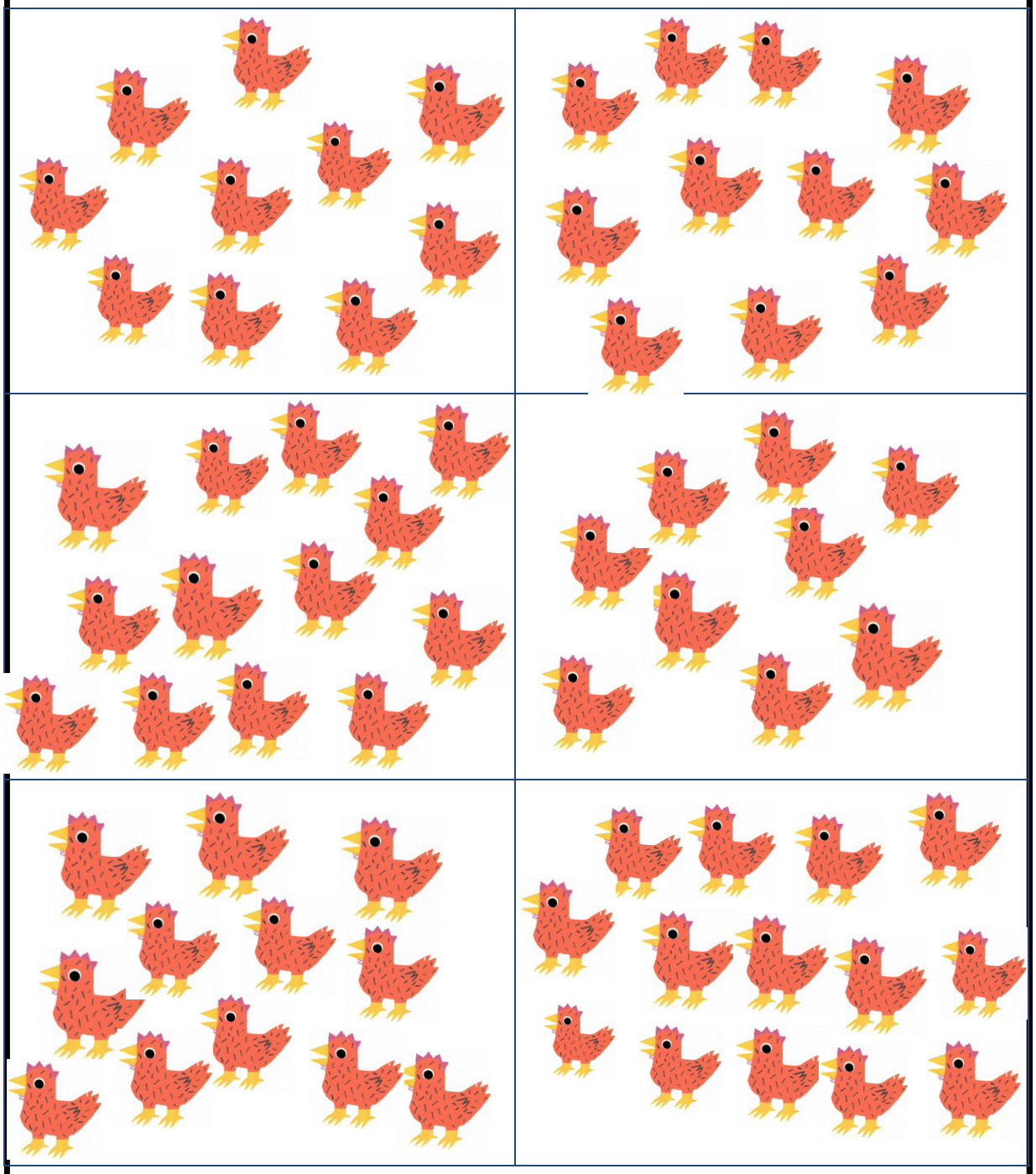

Je compte le nombre de poules et je montre le chiffre qui correspond.

0 1 2 3 4 5 6 7 8 9

10 11 12 13 14 15